Counting

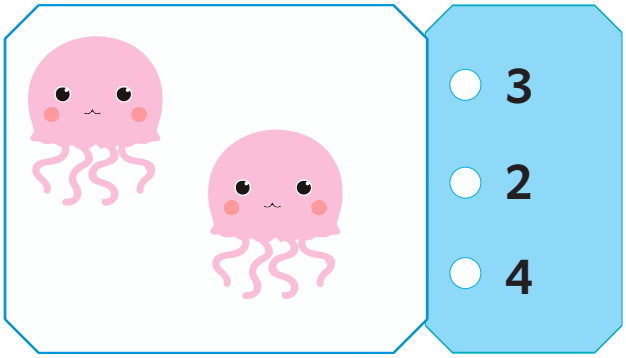

Directions: Count the pictures in each box and circle the correct number.

- 3
- 2
- 4

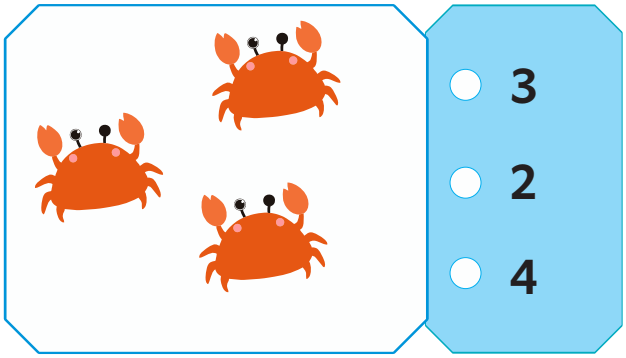

- 3
- 2
- 4

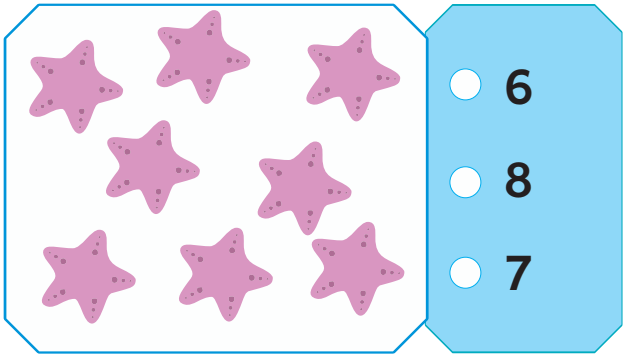

- 6
- 8
- 7

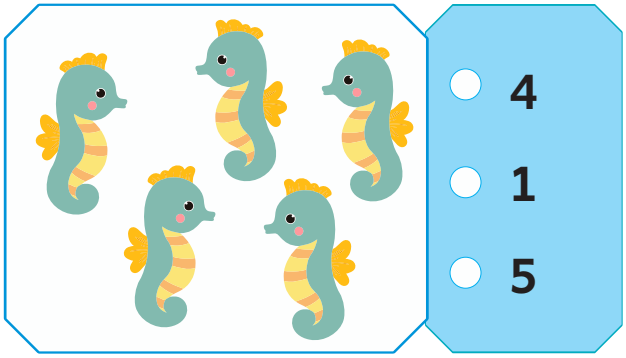

- 4
- 1
- 5

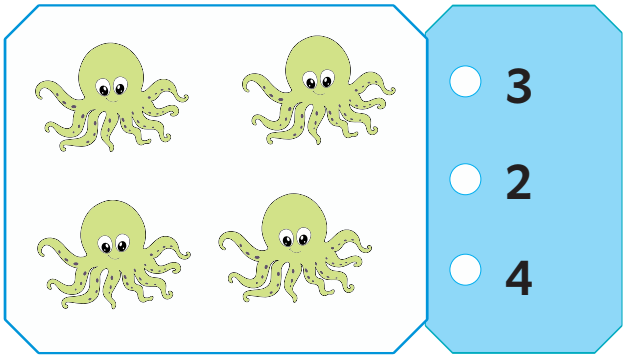

- 3
- 2
- 4

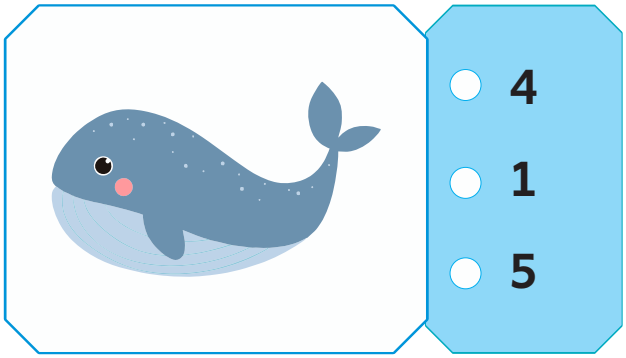

- 4
- 1
- 5

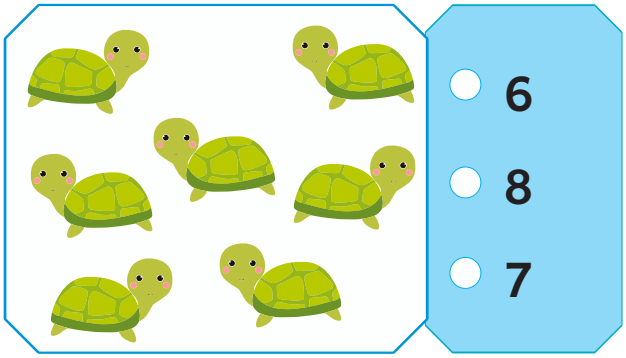

- 6
- 8
- 7

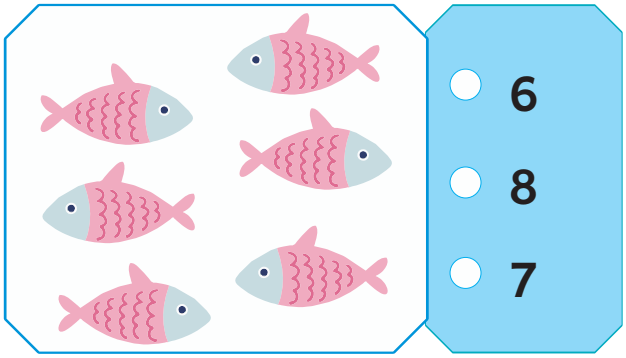

- 6
- 8
- 7