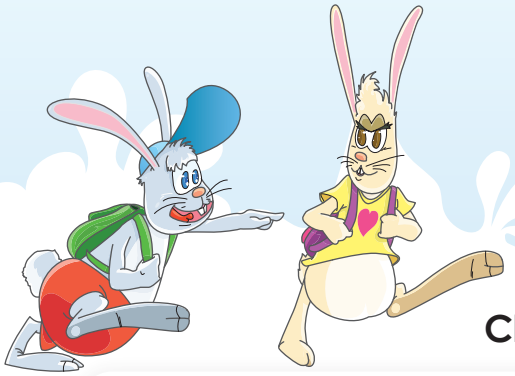

Name:_ _ _ _ _ _ _ _ _ _ Class: _ _ _ _ _ _ _ _ _ _ _

Climate data and predictions

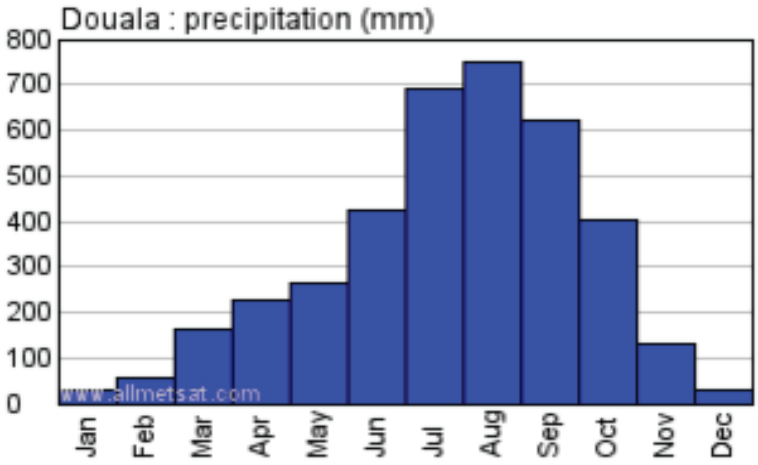

Below is a representation of the average yearly precipitation for Douala (in Cameroon). Study the graph and answer the following questions.

1. What is the average precipitation in January ? _____
2. What is the average precipitation in August ? _____
3. What is the average precipitation in October ? _____
4. Which month has the highest amount of precipitation ? _____
5. Does this graph represent an aspect of weather or of climate ? _____
6. Identify three months that correspond to a relatively dry period in Douala.

   _____

6. Judging from the diagram, what is the climate of Douala ? _____

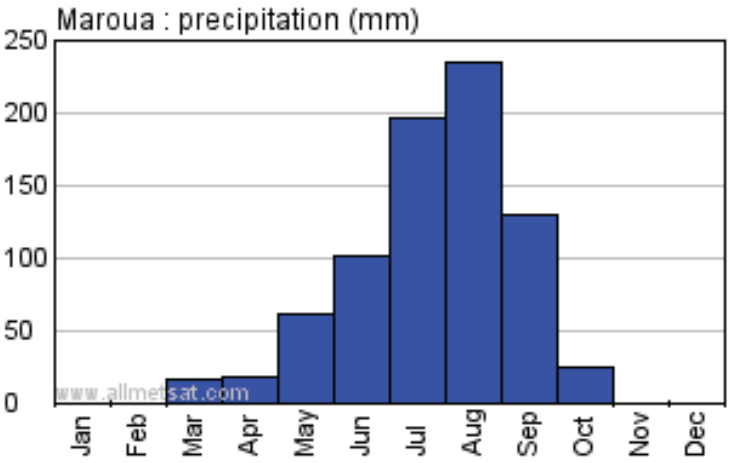

7. The graph above shows the average yearly precipitation in another town (Maroua) in Cameroon. Judging from the diagram, which among the two towns is drier ? _____
8. Which months experience no precipitation in Maroua?

Climate data and predictions

Name:

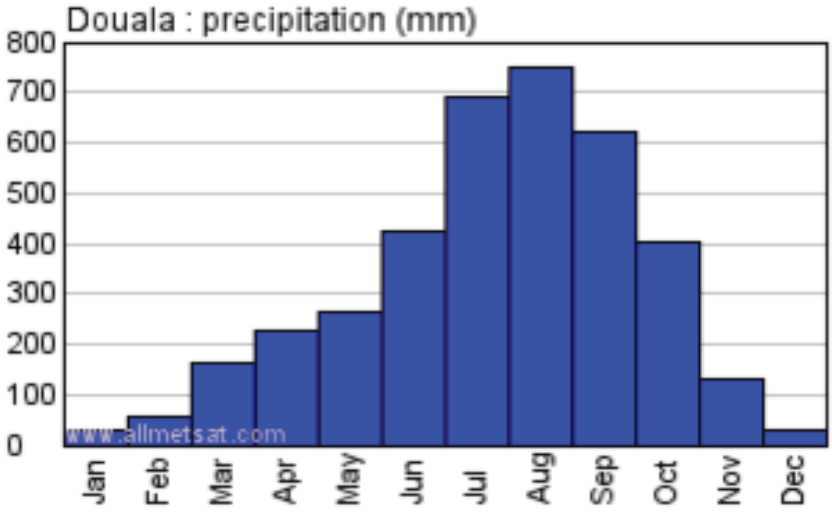

Below is a representation of the average yearly precipitation for Douala (in Cameroon). Study the graph and answer the following questions.

1. What is the average precipitation in January ? 40 mm
2. What is the average precipitation in August ? 740 mm
3. What is the average precipitation in October ? 400 mm
4. Which month has the highest amount of precipitation ? August
5. Does this graph represent an aspect of weather or of climate ? Climate
6. Identify three months that correspond to a relatively dry period in Douala.
   January, February and December
6. Judging from the diagram, what is the climate of Douala ? Rainy Tropical climate

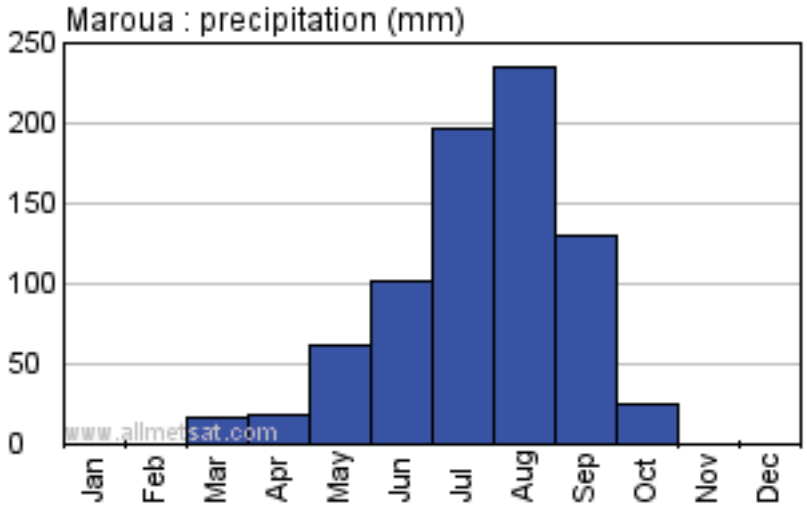

7. The graph above shows the average yearly precipitation in another town (Maroua) in Cameroon. Judging from the diagram, which among the two towns is drier ? Maroua
8. Which months experience no precipitation in Maroua?
   January, February and December