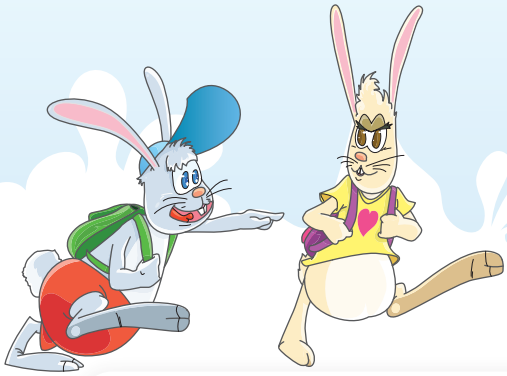

Name:_ _ _ _ _ _ _ _ _ _ _ Class: _ _ _ _ _ _ _ _ _ _ _ _

# Reading a thermometer

1.

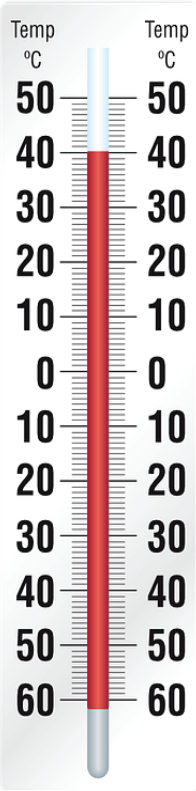

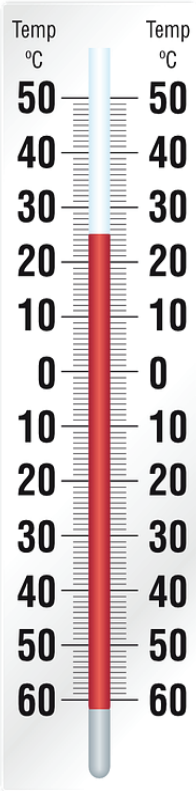

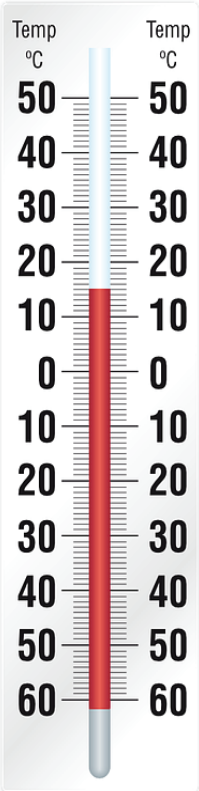

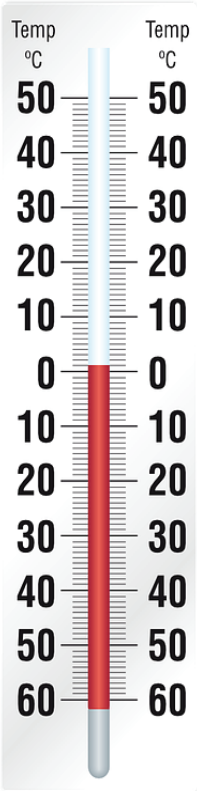

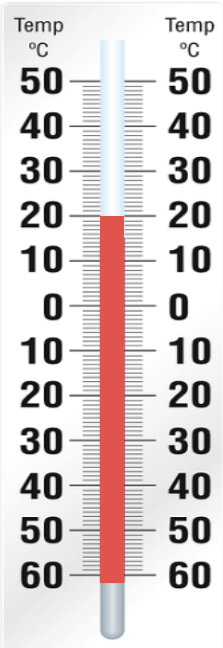

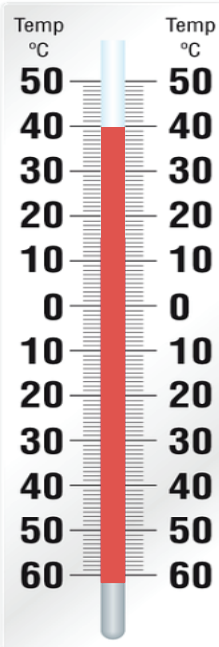

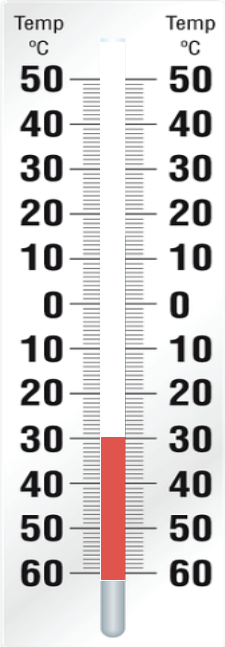

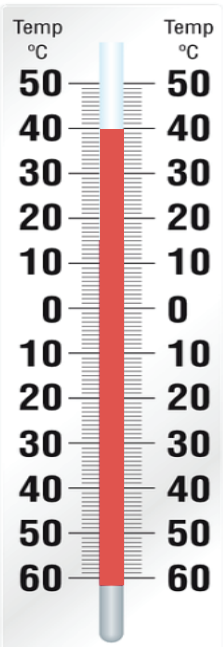

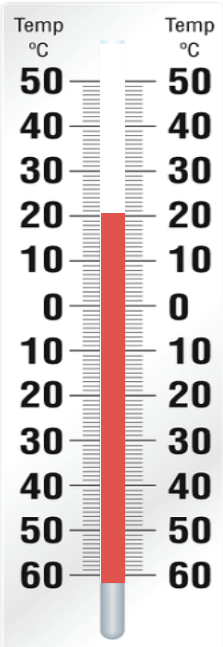

Read and write the temperature of the following thermometers.

Monday ☐ Tuesday ☐ Wednesday ☐ Thursday ☐ Friday ☐

2. **Write down the temparature reading for each day listed above.**